1ねんせい

さくらんぼけいさん ひきざん ステップ３（5）

ねん　　くみ　なまえ

(1) 13-8=

(2) 16-8=

(3) 12-5=

(4) 11-6=

(5) 11-7=

(6) 14-5=

(7) 17-9=

(8) 18-9=

(9) 12-9=

(10) 15-6=

(11) 14-9=

(12) 13-4=

(13) 16-7=

(14) 13-9=

(15) 11-8=

(16) 17-8=

幼児・小学生・中学生向けの無料学習プリントサイト 学習プリント.com

このプリントはウェブサイトで無料ダウンロードできます　http:// 学習プリント .com